Name _____ Date _____Class_____

1.

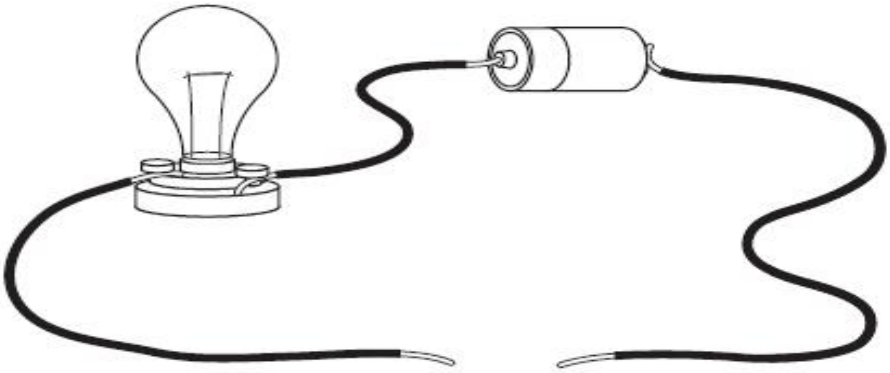

A student plans to make this light bulb glow.
All of the following objects can be used to complete the circuit EXCEPT —

a) a copper penny
b) a plastic comb
c) a metal clip
d) an iron nail

2.

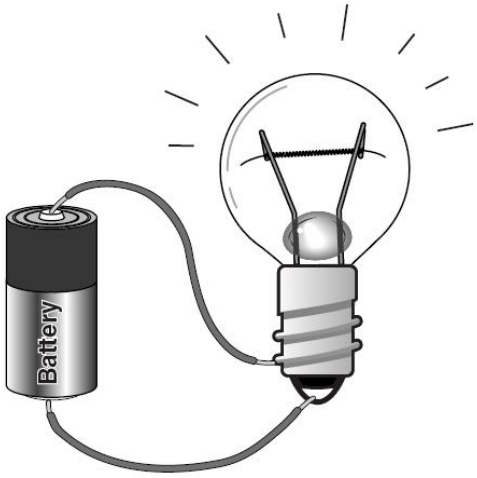

The wires connecting the battery and the light bulb create a closed circuit. What would happen if one of these wires were cut?

a) The battery would lose its charge.
b) The glass would crack.
c) The light would go out.
d) The wire would become hot.

3. Copper wire is often wrapped in plastic. Plastic material is a good —

a) electromagnet
b) insulator
c) circuit
d) current

4.

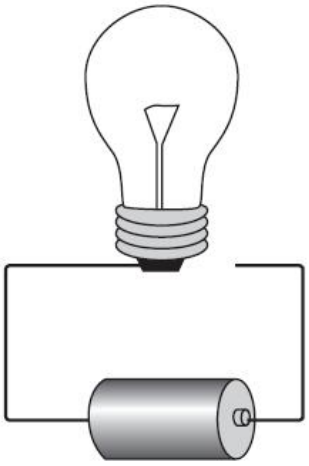

Which of these best completes the circuit?

a) Rubber band
b) Metal nail
c) Leather shoelace
d) Wooden toothpick

5.

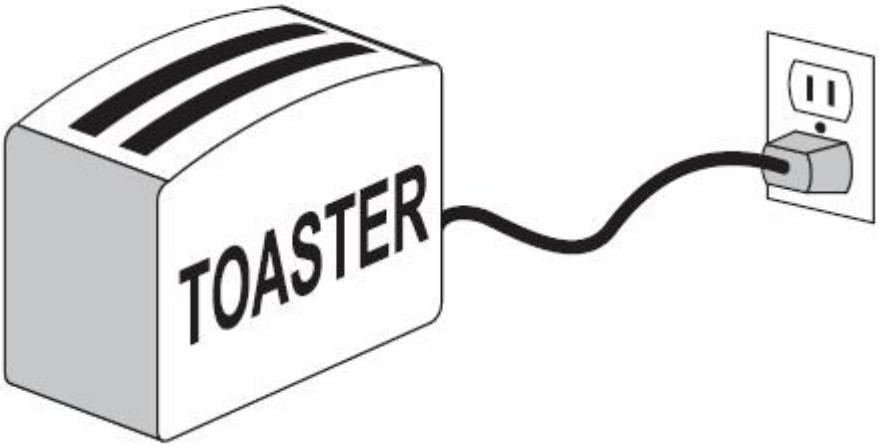

Which form of energy is being used by the toaster?

a) Chemical
b) Electrical
c) Solar
d) Nuclear

6. A class prepared some electric circuits using a battery, connecting wires, and three light bulbs. Which of these circuits can make the three bulbs light?

A

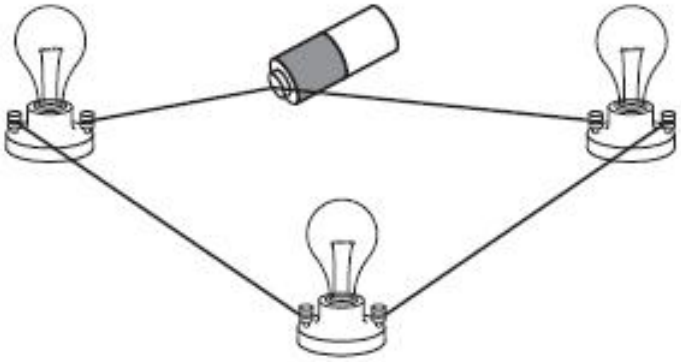

B

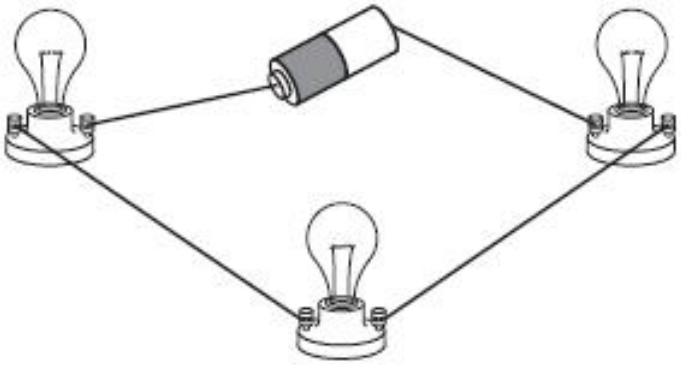

C

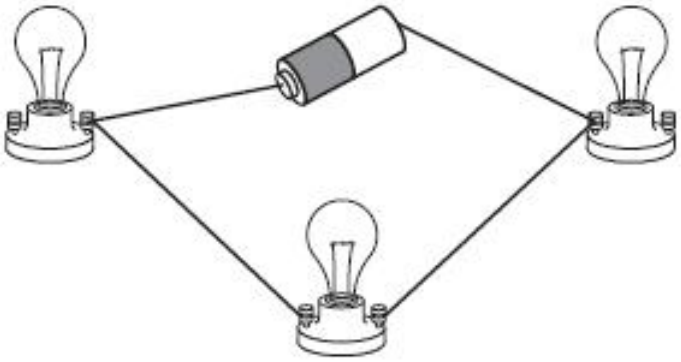

D

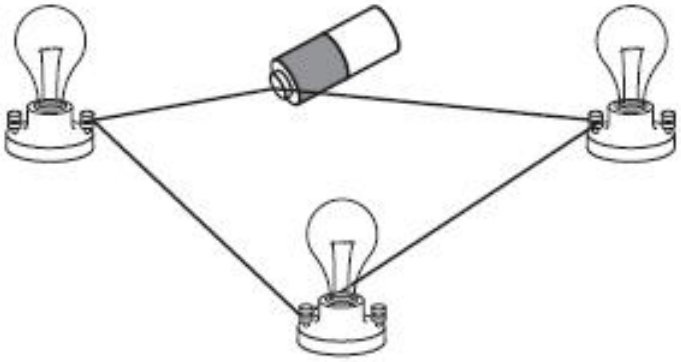

7.

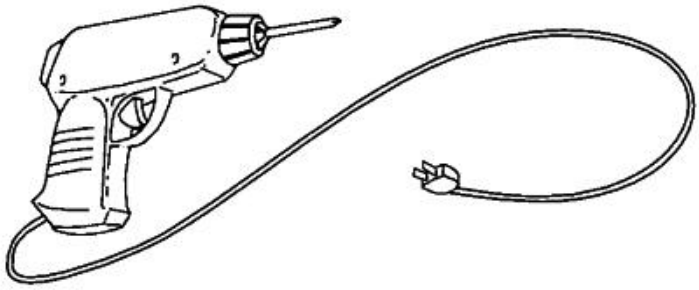

When in operation, this tool transforms electrical energy *mostly* into —

a) chemical energy
b) solar energy
c) sound energy
d) mechanical energy

8. Which of these materials is a good conductor of electricity?

a) Rubber
b) Glass
c) Metal
d) Newspaper

9.

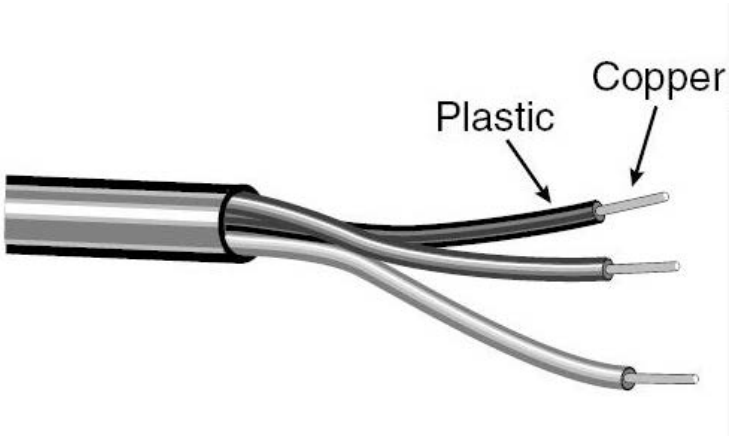

Many electrical wires are wrapped with a plastic coating because plastic is —

a) less expensive than steel
b) more dense than copper
c) able to keep its shape
d) a good insulator

10.

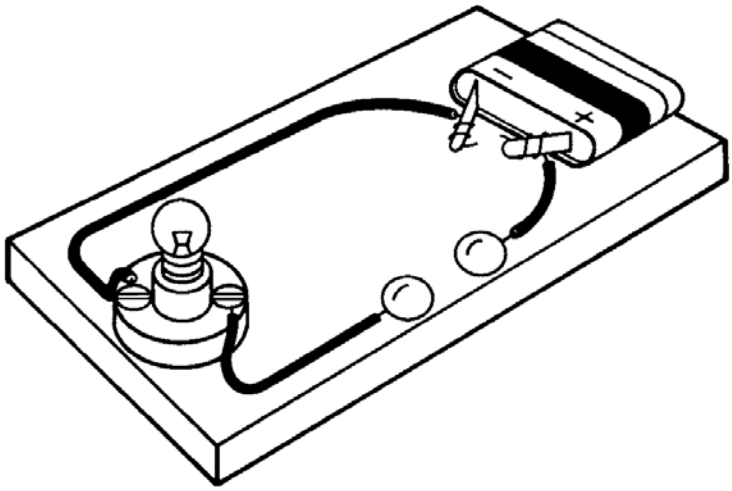

This instrument can be used to see if materials conduct electricity. Which of these groups contains items that could *all* conduct electricity to complete the circuit?

a) Rubber ball, plastic comb, nail
b) Paper clip, penny, screw
c) Cork, dollar bill, tweezers
d) Pencil, eraser, spoon